Drawing with Code

Which shape do the following pieces of code output? Draw!

START
pen down
repeat 4 times
move 100 steps
turn 90 degrees

START
pen down
repeat 2 times
move 200 steps
turn 90 degrees
move 100 steps
turn 90 degrees

START
pen down
repeat 3 times
move 100 steps
turn 120 degrees

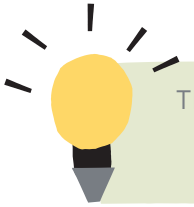

The pen moves right by default.

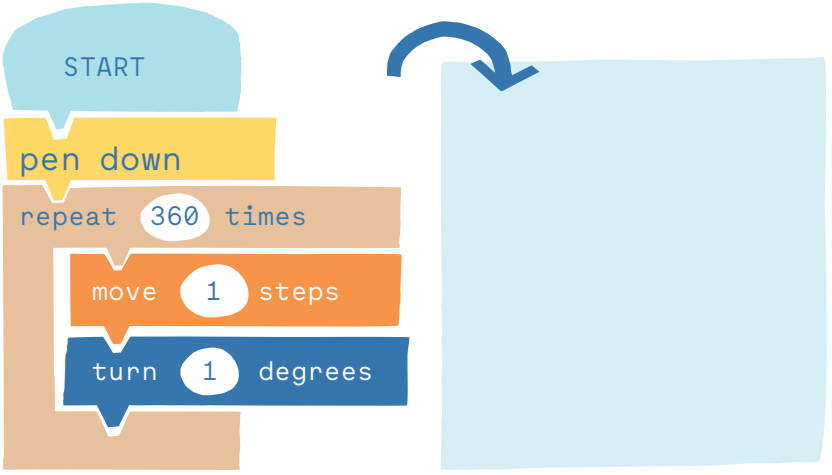

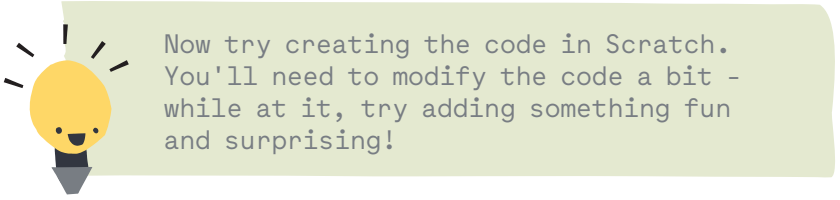

START
pen down
repeat 360 times
move 1 steps
turn 1 degrees

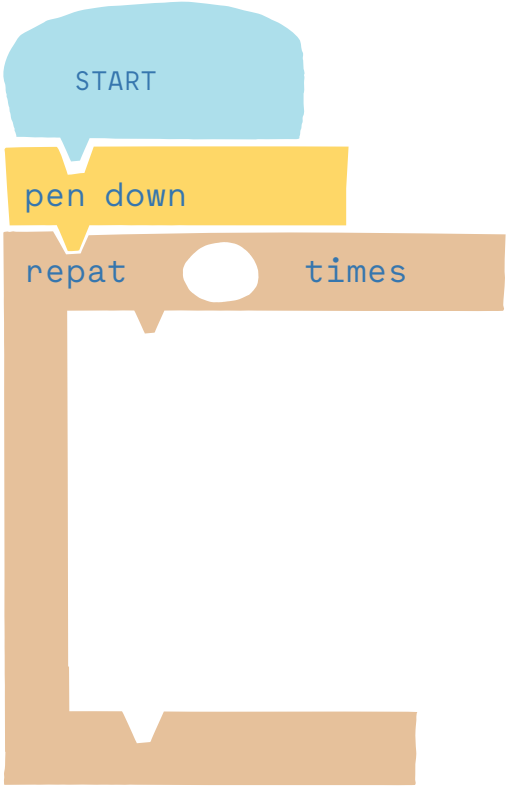

Now try creating the code in Scratch.
You'll need to modify the code a bit -
while at it, try adding something fun
and surprising!

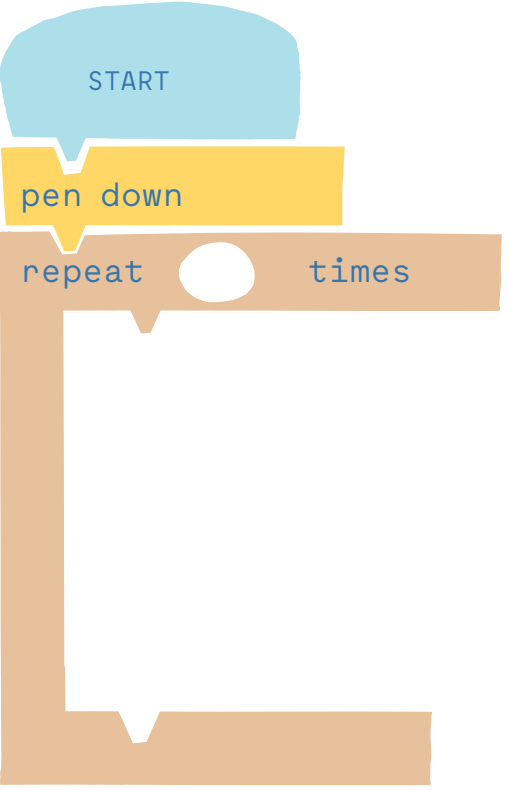

START
pen down
repat times

START
pen down
repeat times